Name: _____ Date: _____

Life Science Period: _____

Genetics

punnett square practice

1. Let's say that in seals, the gene for the length of the whiskers has two alleles. The dominant allele (W) codes long whiskers and the recessive allele (w) codes for short whiskers.

   a. What is the probability of producing offspring that have short whiskers from a cross of two long-whiskered seals, one that is *homozygous dominant* and one that is *heterozygous*? Show your work on the punnett square.

_____ % long whiskers

_____ % short whiskers

   b. If one parent seal is a *heterozygous* long-whisker and the other is *short-whiskered*, what is the probability that the offspring will have short whiskers?

_____ % long whiskers

_____ % short whiskers

2. In purple people eaters, one horn (H) is dominant and no horns (h) is recessive. Complete the punnett square to show the cross of *two hybrid* purple people eaters. Summarize the genotypes and phenotypes of the possible offspring.

Possible genotypes of offspring:

Possible phenotypes of offspring:

3. In cats, long hair (L) is dominant over short hair (l). Complete the punnett square to show a cross between *two short-haired* cats.

What is the probability that the parents will produce a short-haired kitten?

_____ %

4. In Noombats, yellow bellies (Y) are dominant over green bellies (y).

   a. Complete the punnett square to show a cross between a *purebred yellow* bellied noombat and a noombat that is a *hybrid* for belly color. What is the probability that the parents will have yellow bellied offspring?

_____ % yellow bellied

_____ % green bellied

   b. Is it possible for two yellow bellied noombats to have a green bellied child? Identify the genotypes of the parents and complete the cross on the punnett square.

   a. Genotypes of the parents:

      _____ and _____

   b. Can the yellow bellied parents produce a green bellied child?

      _____

   c. If yes, explain how and identify what the probability would be.